**Reminders 9-13-10:**

**-3rd Webassign Due 9/16**

**-Exam 1 Monday Sept 20 Homework 1-3.**

**-Quiz Wednesday on Kinematics**

**-Conceptual Questions on Kinematics Wednesday (Printout from BlackBoard.**

**Objectives:**

**-Equations of Motion for Constant Acceleration**

**-Examples**

- An 3000kg truck is traveling at 20.0 mph to the right. It then accelerates at a rate of 5.0 mph/s in 10.0s (to the right).
  - What is its acceleration in ft/s²?
  - What is the speed of the truck after 10.0s?
  - What is the net force acting on it?

$$\vec{a} = \frac{\Delta \vec{v}}{\Delta t} \qquad \boxed{a = \frac{v_f - v_i}{\Delta t}}$$

$$5.0 \frac{\cancel{m}}{\cancel{h} \cdot s} \cdot \frac{5280 ft}{\cancel{m}} \cdot \frac{1 \cancel{h}}{3600 s} = 7.33 \frac{ft}{s^2}$$

$$a \Delta t = v_f - v_i$$

$$\boxed{v_f = v_i + a \Delta t}$$

$$= \left(20.0 \frac{mi}{h}\right) + \left(5.0 \frac{mph}{s}\right)(10.0 s)$$

$$= 70.0 \text{ mph}$$

Convert 20 mph to ft/s

$$20 \frac{mi}{h} \cdot \left(\frac{5280 ft}{m} \quad \frac{1 h}{3600 s}\right) = 29.33 ft/s$$

$1.46\overline{6}$

$$= 29.33 ft/s + \left(7.33 \frac{ft}{s^2}\right)(10.0 s)$$

$$= 29.33 ft/s + 73.33 ft/s$$

$$= 102.66 ft/s$$

$$F_{net} = ma$$

$$= (3000 kg)\left(\frac{7.33 ft}{s^2}\right)\left(.305 \frac{m}{ft}\right)$$

$$= 6700 N$$

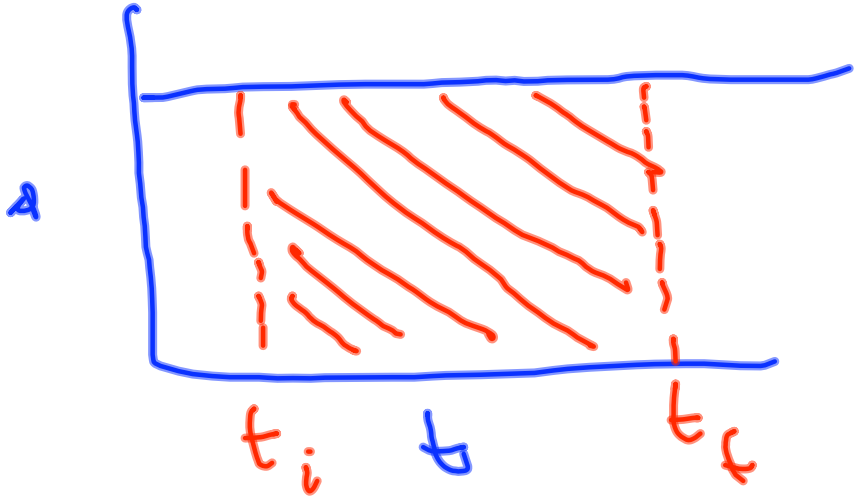


$$a = \frac{\Delta v}{\Delta t}$$

$$\Delta v = a \Delta t$$

$$\text{Area} = a(t_f - t_i) = a \Delta t$$

$$v_f - v_i = a \Delta t$$

$$\boxed{v_f = v_i + a \Delta t}$$

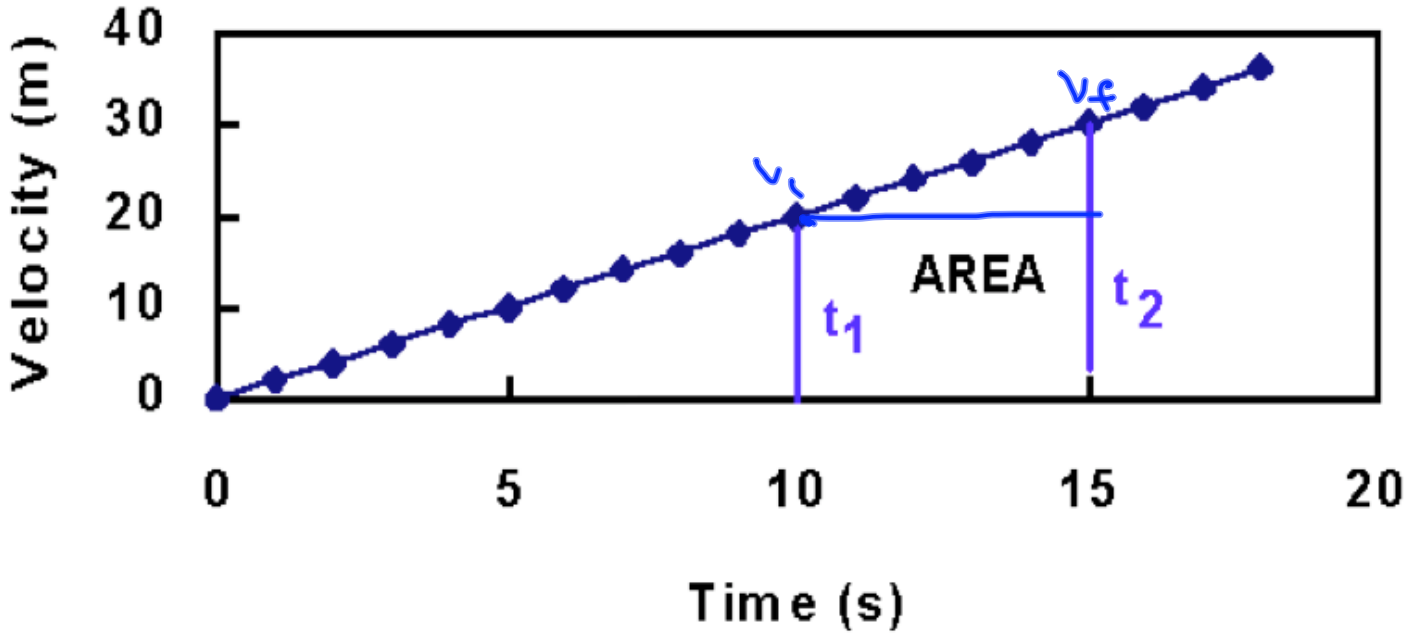


Rectangle $= v_i(t_2 - t_i)$

Triangle $= \frac{1}{2}(t_2 - t_1)(v_f - v_i)$

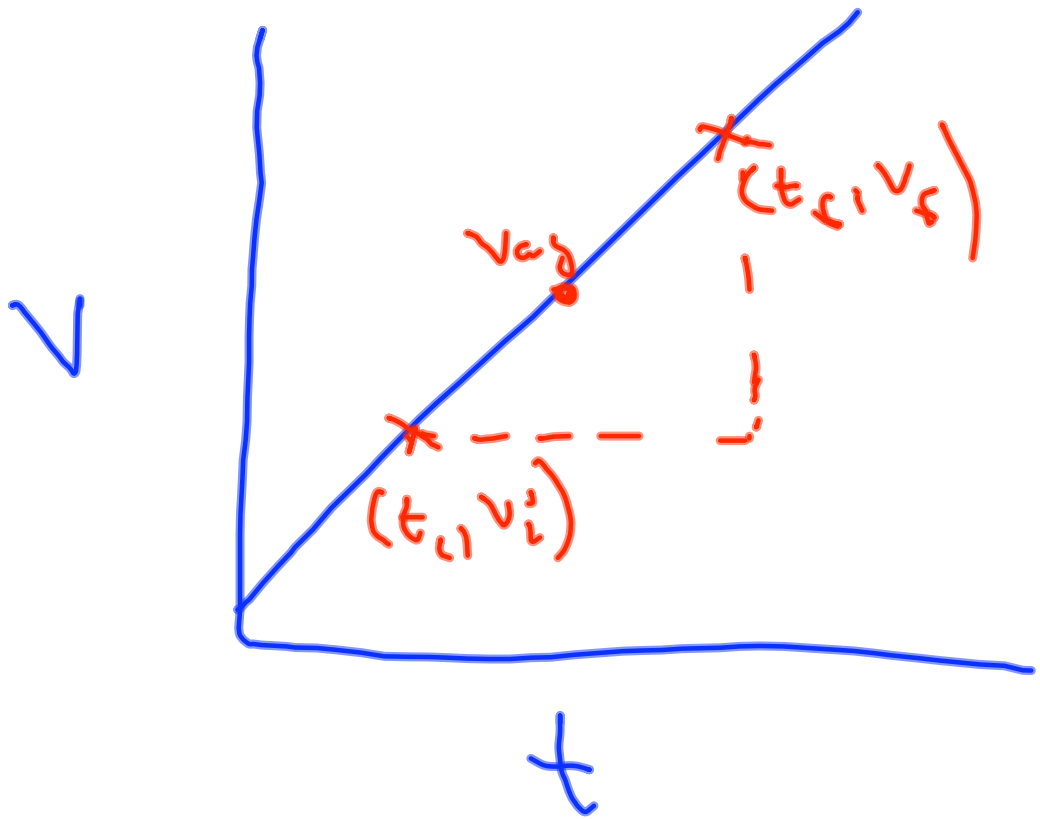

$$\Delta x = v_i \Delta t + \frac{1}{2}\Delta t(v_f - v_i)$$

$$= v_i \Delta t + \frac{1}{2}\Delta t(a \Delta t)$$

$$= \boxed{v_i t + \frac{1}{2} a (\Delta t)^2}$$

$$v_{avg} = \frac{v_i + v_f}{2} = \frac{\Delta x}{\Delta t}$$

# Example

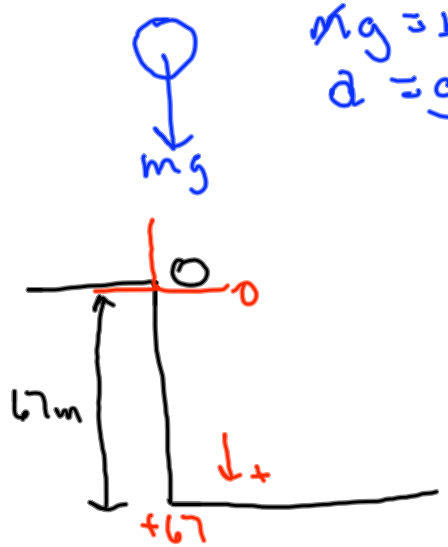

- An object is dropped from a 67 m high building. Ignore air friction.
  - How long will it take to get to the ground?
  - What will the average velocity be from the top of the building to the bottom?

$\cancel{m}g = \cancel{m}a$

$a = g$

$v_i = 0$

$a = +9.8\,m/s^2$

$\Delta x = \frac{1}{2} a t^2$

$\sqrt{\frac{2\Delta x}{a}} = t$

$\sqrt{\frac{2(67m)}{9.80\,m/s^2}} = t = \underline{3.7s}$

$v_{avg} = \frac{\Delta y}{\Delta t} = \frac{67m}{3.7s} = 18\ m/s$ down

$v_{avg} = \frac{v_f}{2}$

$v_f = 2v_{avg} = 36\ m/s$

# Example

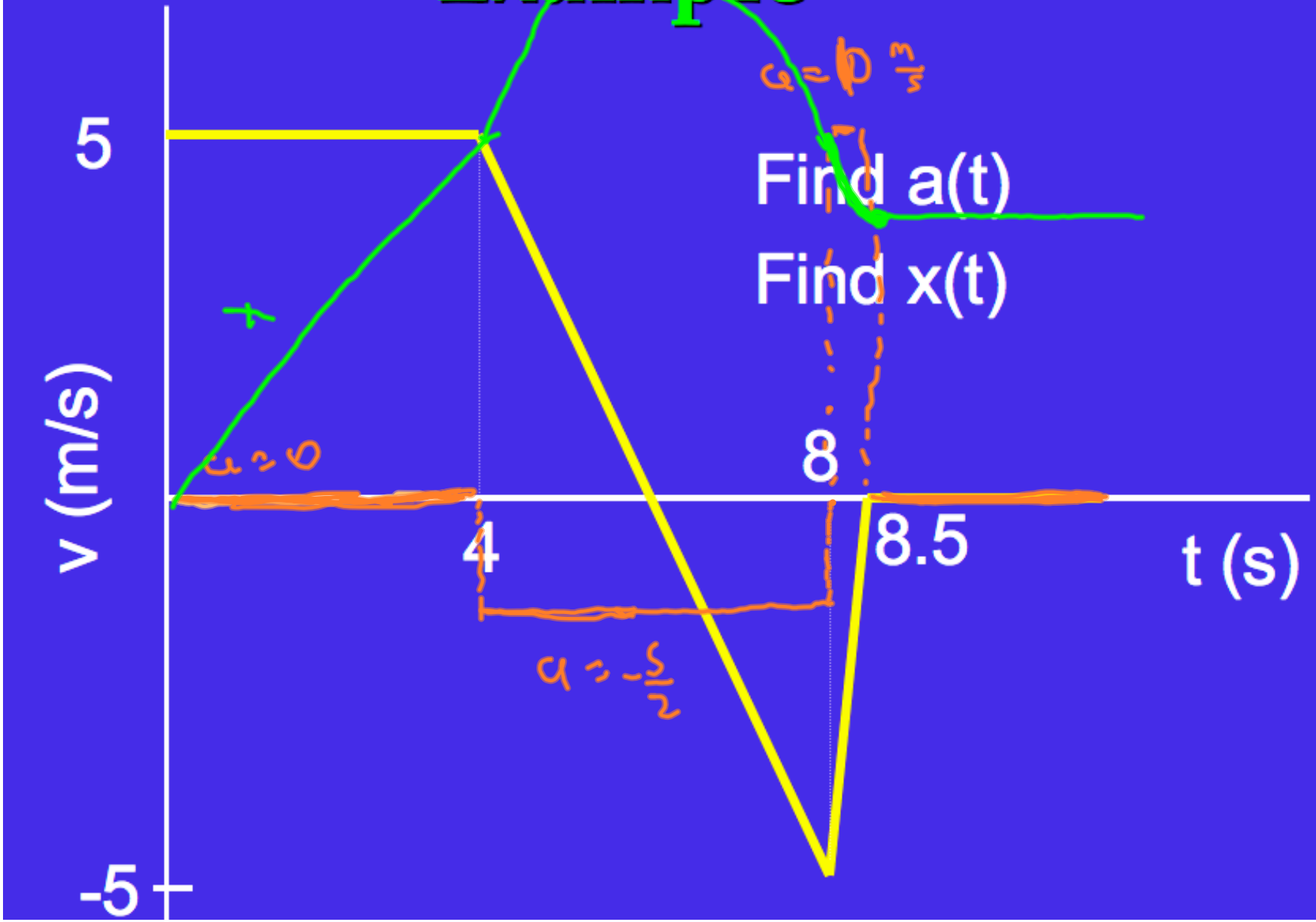